Year 1 PROMPT sheet

1/1 Count to 100

	1	2	3	4	5	6	7	8	9	10
	11	12	13	14	15	16	17	18	19	20
	21	22	23	24	25	26	27	28	29	30
	31	32	33	34	35	36	37	38	39	40
•	41	42	43	44	45	46	47	48	49	50
	51	52	53	54	55	56	57	58	59	60
	61	62	63	64	65	66	67	68	69	70
•	71	72	73	74	75	76	77	78	79	80
	81	82	83	84	85	86	87	88	89	90
	91	92	93	94	95	96	97	98	99	100

1/2 Count in twos

1	2	3	4	5	6	7	8	9	10
11	12	13	14	15	16	17	18	19	20
21	22	23	24	25	26	27	28	29	30
31	32	33	34	35	36	37	38	39	40
41	42	43	44	45	46	47	48	49	50

They are all EVEN
They all end in 0 or 2 or 4 or 6 or 8



1/2 Count in fives

-· - <u>-</u>	· = <u></u>								
1	2	3	4	5	6	7	8	9	10
11	12	13	14	15	16	17	18	19	20
21	22	23	24	25	26	27	28	29	30
31	32	33	34	35	36	37	38	39	40
41	42	43	44	45	46	47	48	49	50

They all end in 0 or 5



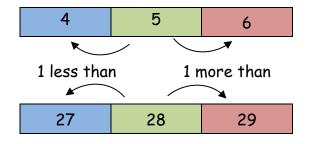
1/2 Count in 10s

1	2	3	4	5	6	7	8	9	10
11	12	13	14	15	16	17	18	19	20
21	22	23	24	25	26	27	28	29	30
31	32	33	34	35	36	37	38	39	40
41	42	43	44	45	46	47	48	49	50

They all end in 0



1/3 One more or less



1/4 Numbers as objects



Max has MORE than Ann Max has the MOST

Ann has LESS than Max
Ann has the LEAST

1/5 Numbers in figures and words

		_		
1	one		11	eleven
2	two		12	twelve
3	three		13	thirteen
4	four		14	fourteen
5	five		15	fifteen
6	six		16	sixteen
7	seven		17	seventeen
8	eight		18	eighteen
9	nine		19	nineteen
10	ten		20	twenty

1/6 Mathematical statements involving (+) (-) and (=)

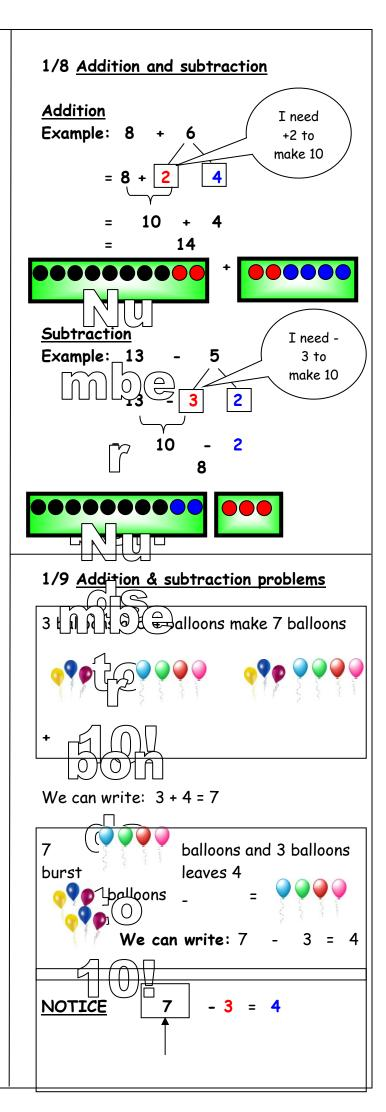
We read: 3 added to 4 makes 7

We write: 3 + 4 = 7

We read: 7 subtract 3 makes 4

We write: 7 - 3 = 4

1/7 Number bonds 10 - 1 = 9OR 10 - 9 = 110 - 2 = 8OR 10 - 8 = 210 - 3 = 7OR 10 - 7 = 310 - 4 = 6OR 10 - 6 = 45 + 5 = 1010 - 5 = 5



3 + 4

1/10 Multiplication and division

A gardener sows some bean seeds

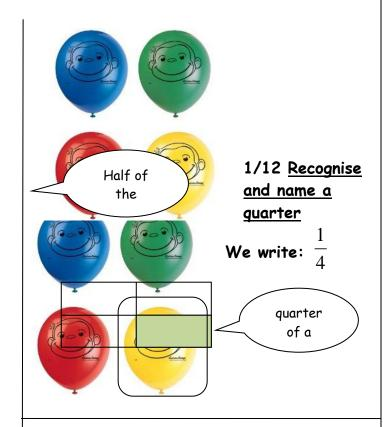


How many seeds did he plant?

Answer: $3 \times 5 = 15$ or $5 \times 3 = 15$

> The gardener planted 15 seeds in 3 rows. How many seeds in each row?

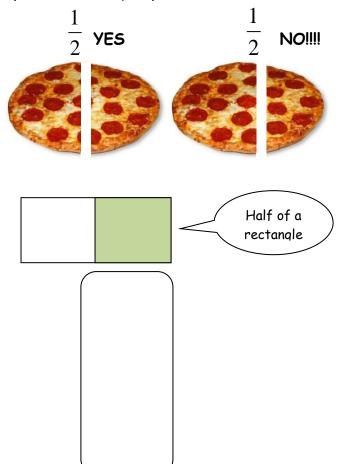
Answer: $15 \div 3 = 5$

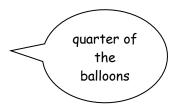


1/11 Recognise and name a half

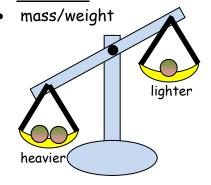
We write: $\frac{1}{2}$

Split into two equal parts






1/13 Measures



• capacity/volume



• time





slower

less

• length



more

1/14 Measuring

mass/weightweight of an apple - grams



weight of a boy - kilograms

• capacity/volume medicine spoon - millilitres



bucket of water - litres





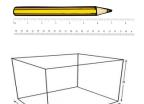


sleep - hours



Length

A pencil - centimetres



Road distance-kilometres

The school hall - metres




1/15 Value of coins



1/15 Value of notes













1/17 <u>Dates</u>

To write the date

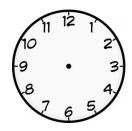
Today is Thursday 3rd April 2014 1/18 Tell the time

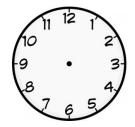
The long pointer is called the MINUTE hand.





The short pointer is called the HOUR hand When the <u>long pointer</u> is on 12, we say <u>o'clock</u>




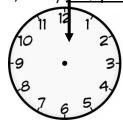


8 o'clock

3 o'clock

When the long pointer is on 6, we say half past'





Half past 2

Half past 9

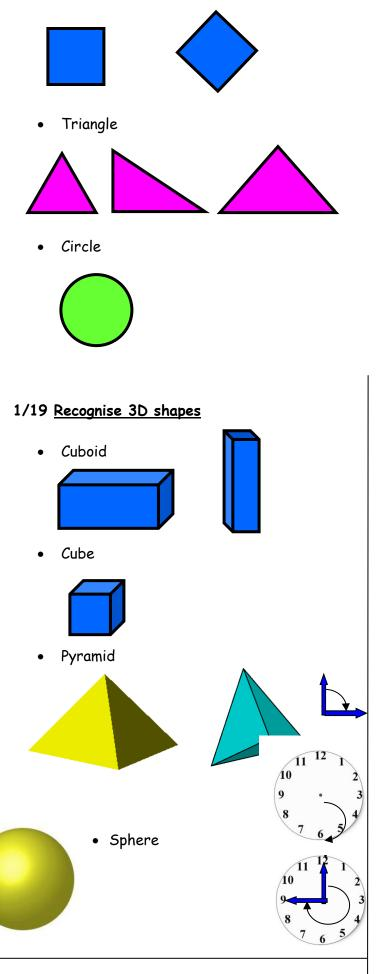
1/19 Recognise 2D shapes

Rectangle

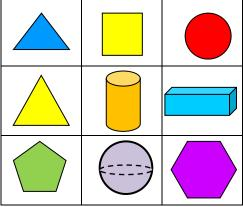




Square



Position



What shape is above the cuboid?

Answer: circle

What shape is below/under the blue triangle?

Answer: yellow triangle

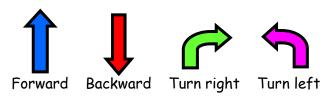
What shape is right of the green pentagon?

Answer: sphere

What shape is left of the circle?

Answer: square

Direction



Movement

ANTICLOCKWISE







Clockwise (1 right angle) or ‡ turn

Clockwise(2 right angles) or $\frac{1}{2}$ turn

Clockwise(3 right angles) or $\frac{3}{4}$ turn

1/20 Position, direction and movement